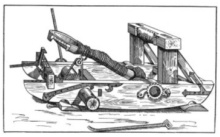

NAME:_____ Roll No:_____ Group:_____

ASSIGNMENT - 4.
STRUCTURAL ENGINEERING COMPONENT
DESIGN AGAINST FAILURE UNDER *DYNAMIC* ACTIONS

The following tasks are based on the lecture delivered in the class i.e designing the structural failure under *dynamic* loads. Complete the following **individually, copying will be dealt with severely.**

Notes:

1. Excel spreadsheet to be created for Q1, Q2 (a) and Q3 and evaluated by end of 2 hour class.
2. The print of this word document with **graphs (with Name and Roll No in text box)** and **hand written conclusion, name and roll number on every page**, stapled together, is to be submitted in next Tutorial class (if it is a holiday, then as instructed). Submit your documents on time. No extensions will be granted.

Despite this list, try and enjoy the assignment and try to think around the subject as much as possible and take from it any tips that you might use with your own Catapult.

When you have built your own mangonel, with your own choice of rotating arm, L2 part (ie spoon: material, diameter and length) and having measured the rotational velocity on impact using the electronic component of this project, then the procedures in Assignments 3 and 4 should allow you to make a reasonable prediction as to whether your chosen arm is likely to fail statically when fully loaded or dynamically when the missile is released. It would clearly be desirable to avoid an unexpected structural failure of any part during the competition!

Marking Scheme:Assignment 4 (10Marks) =10%
Evaluation at end of 2 Hours Tutorial: 5 Marks
Evaluation from printout submission:5 Marks

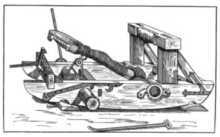

NAME:_____ Roll No:_____ Group:_____

TUTORIAL CLASS EVALUATION Q1-Q3. [5 Marks]

Q1. A dowel of 0.006mdiameter (d), a beam span of 0.3m, fails at a static failure load of 47N. Calculate the static failure stressin Excel sheet.

(Evaluated at the end of the Tutorial class)

Measured			Calculated			Actual strength
Span	Dia	Failure Force	M=PL/4	y=d/2	I=πd^4/64	σ=y*M/I
L mm	d mm	P N	Nmm	mm	mm^4	MPa(N/mm^2)

Q2.

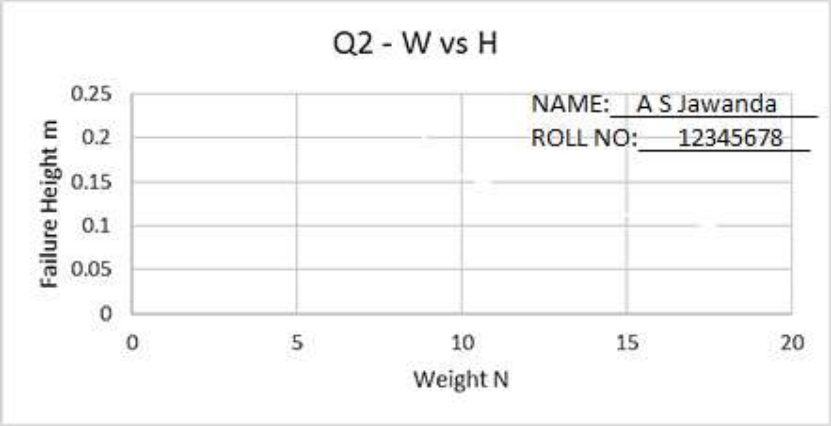

(a) A series of dynamic tests were performed where weights of different magnitude were dropped onto the dowel span from different heights. The following table was produced;

Mass (kg)	Weight (N)	Height Failure (m)	Strike Velocity m/s

Insert a plot of weight against drop height to failure for the impact experiment.

(Table and Plot Evaluated at the end of the Tutorial class)

(b)

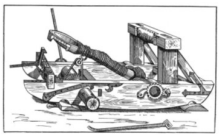

Comment on the shape of the plot and the magnitude of the values to failure when compared to the static failure load.

_____

_____

_____

_____

_____

_____

NAME:_____ Roll No:_____ Group:_____

Q3.

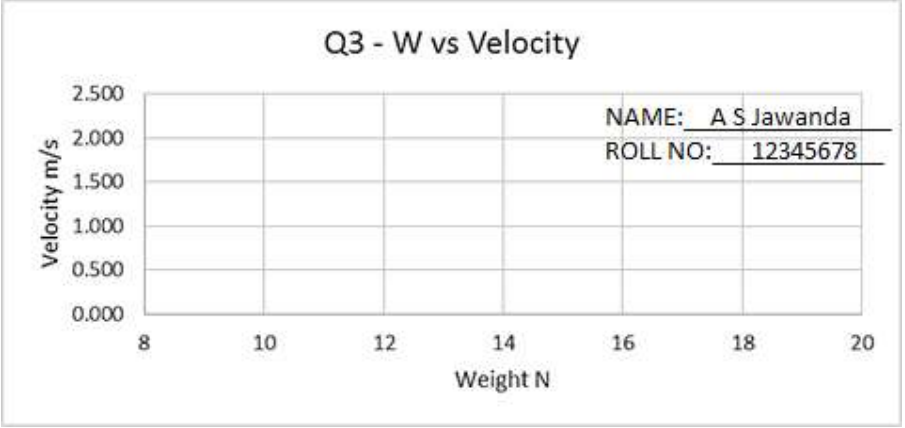

(a) From the tabulated the theoretical velocity on impact for the masses dropped from their respective heights from Q2 produce a plot.

(Plot Evaluated at the end of the Tutorial class)

(b) Comment on this plot in comparison with the plot in Q2 above.

Q4. Using *Scenario 4: Case 1* from the lecture 3 and 4supplementary notes, assuming a Dynamic Magnification Factor of 2, calculate the approximate maximum dynamic force that might be applied to the beam of Q1 inducing a stress equal to the static failure stress.

Q5. Using *Scenario 4: Case 2* in the lecture 3 and 4supplementary notes, calculate the mass density, γ, (in units of kg/m^3) of the timber dowel beam, the mass per unit length, **m**., (in kg/m) and the load per unit length, ω, (in N/m). The mass of the dowel was measured to be m=4.7g, 6mm diameter and the total length equal to L=0.3m

[3]

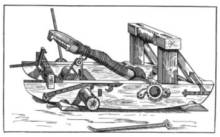

NAME:_____ Roll No:_____ Group:_____

Q6. Using this value for **m**, and selecting an overhang for the arm of 0.2m (see Figure 3(b) in the lecture notes and slide 7 of lecture), calculate the theoretical deflection of this cantilever of length L_2,6mm diameter, under a static point load equivalent to its own weight when in fully cocked state of the Mangonel arm. The value of the Young's modulus of elasticity, E, can be assumed from the lecture notes.

Q7. Due to the dynamic effect of a rotating cantilever, assumed equivalent to a drop height of h, calculate the Dynamic Magnification Factor for a variety of realistic impact velocities, using equation (4) in the lecture supplementary notes. You should use here the impact velocities of Q2.

δstatic = **Weight of L2=**	**Height h (m)**	**Velocity m/s**	DMF

Q8. Takethe velocity corresponding to the drop height of 0.25m (giving rise to a corresponding DMF) and check that this velocity on impact will not cause the cantilever of L_2=0.2m to fail, taking failure stress from Q1, remembering that the dynamic stress can be approximated to $\sigma_{dynamic} = \sigma_{static}$ x DMF, where $\sigma_{static}$is from last equation in lecture notes.